Stavby z kociek

Meno a priezvisko: .....

1.

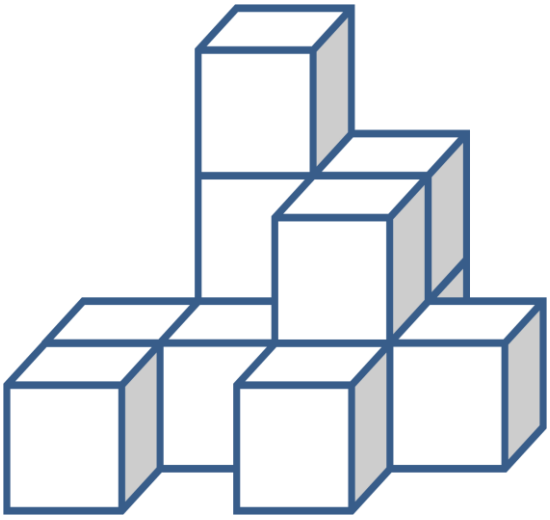

Z koľkých kociek sa skladá táto stavba

   .....

2. Nakresli jej stopu

3. Vyznač nárys, bokorys a pôdorys stavby

Nárys Bokorys Pôdorys

4. Zakóduj stavbu

© 2012 Megy

1.

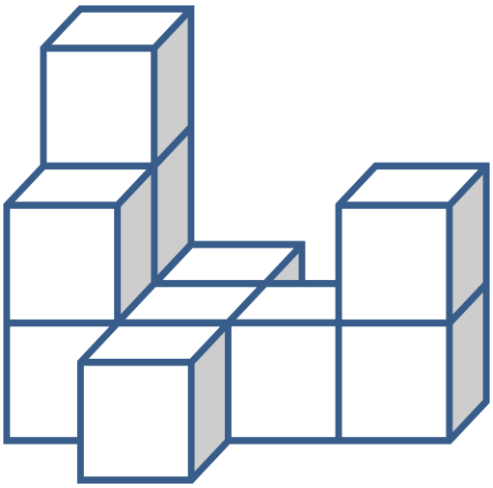

Z koľkých kociek sa skladá táto stavba

.....

2. Nakresli jej stopu

3. Vyznač nárys, bokorys a pôdorys stavby

Nárys Bokorys Pôdorys

4. Zakóduj stavbu

© 2012 Megy

1.

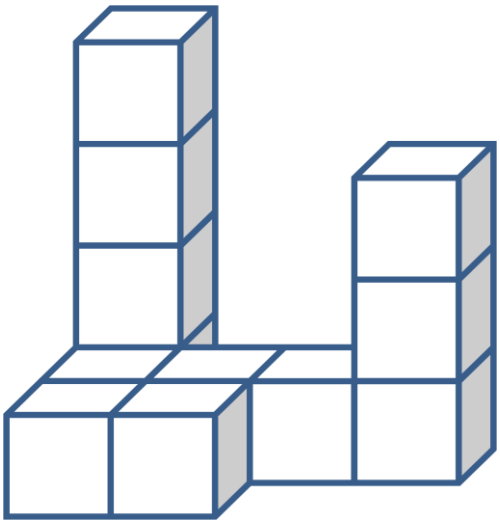

Z koľkých kociek sa skladá táto stavba

.....

2. Nakresli jej stopu

3. Vyznač nárys, bokorys a pôdorys stavby

Nárys Bokorys Pôdorys

4. Zakóduj stavbu

© 2012 Megy

1.

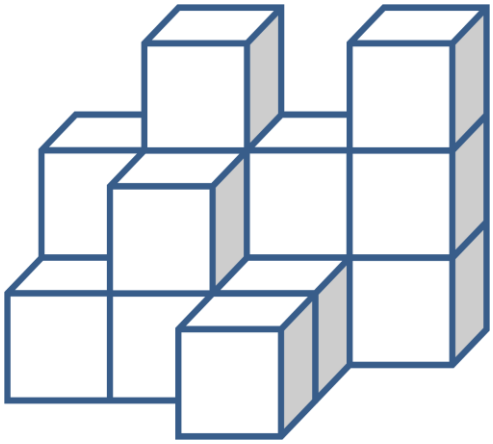

Z koľkých kociek sa skladá táto stavba

.....

2. Nakresli jej stopu

3. Vyznač nárys, bokorys a pôdorys stavby

Nárys Bokorys Pôdorys

4. Zakóduj stavbu

© 2012 Megy